Name: _____

Telling Time

Directions: Draw in the correct time.

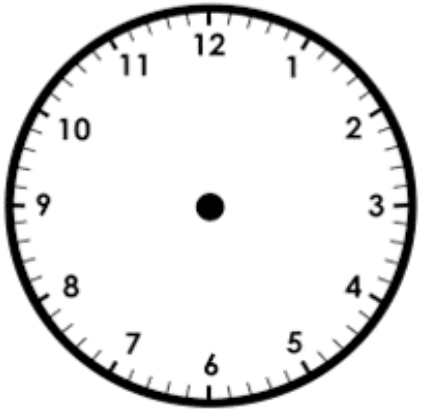

2:00

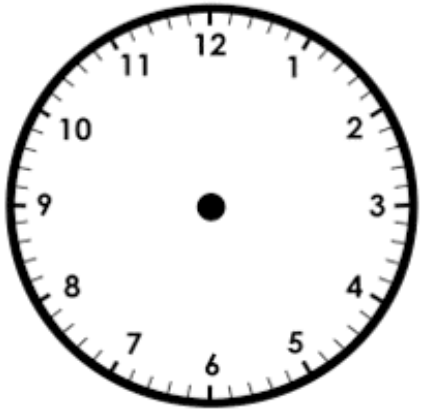

4:00

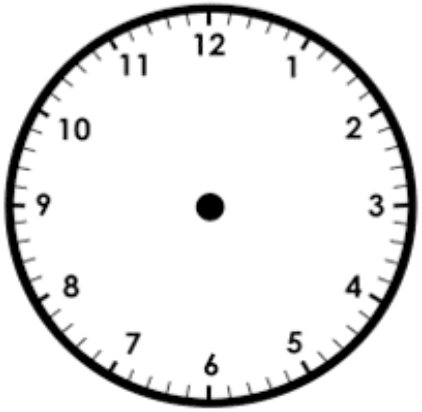

8:00

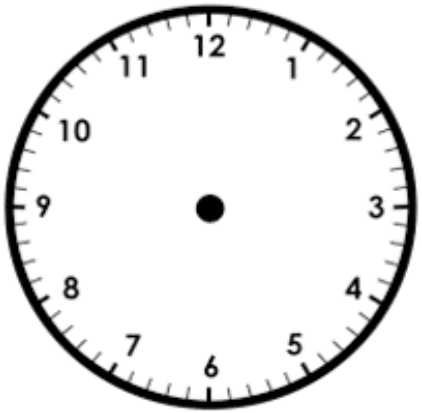

2:30

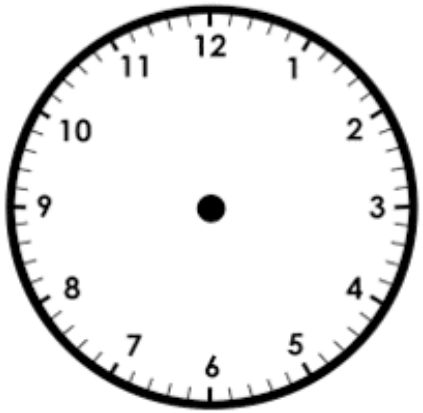

4:30

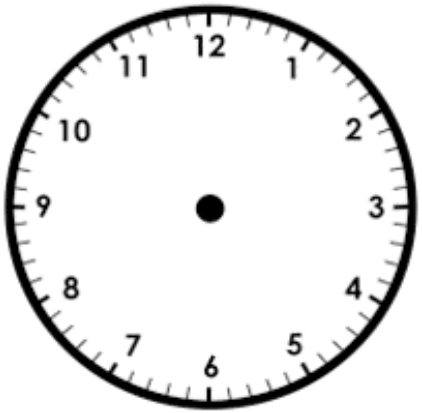

8:30

© Freeology.com