Name: _____

Telling Time

Directions: Draw in the correct time.

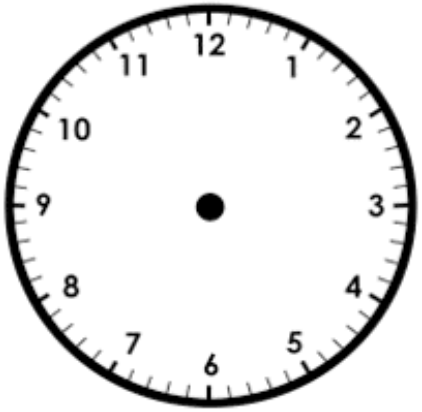

12:00

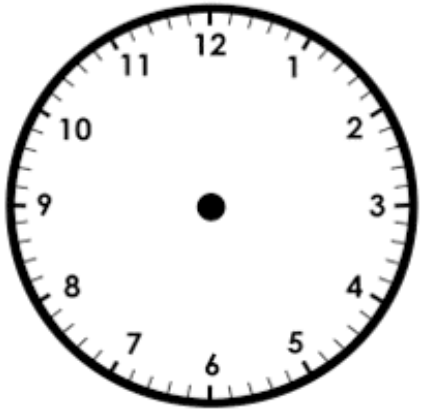

4:30

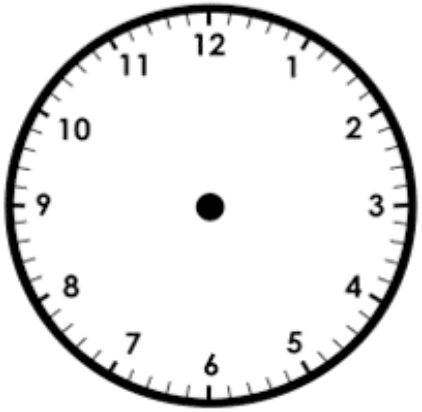

2:15

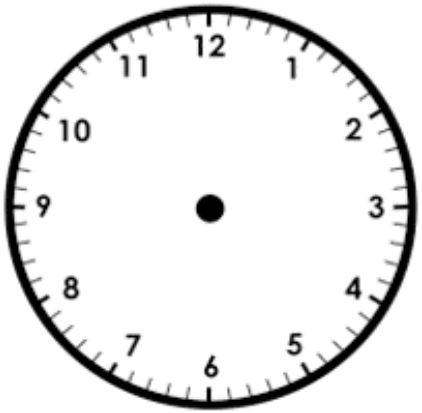

5:45

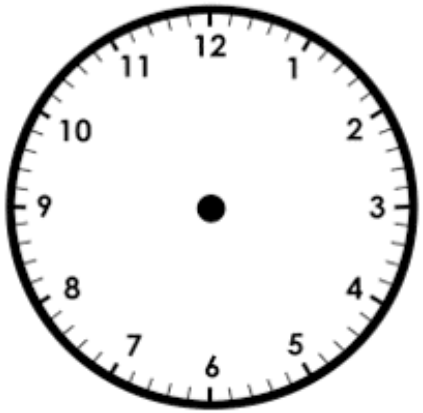

6:25

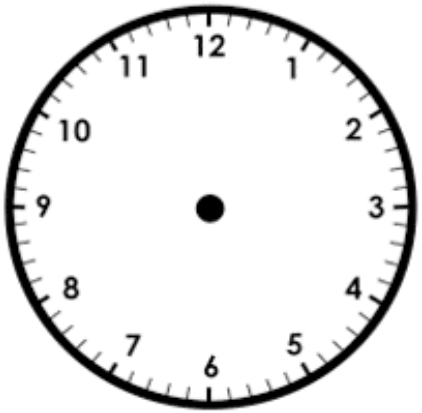

11:10

© Freeology.com