Name: _____

Telling Time

Directions: Draw in the correct time.

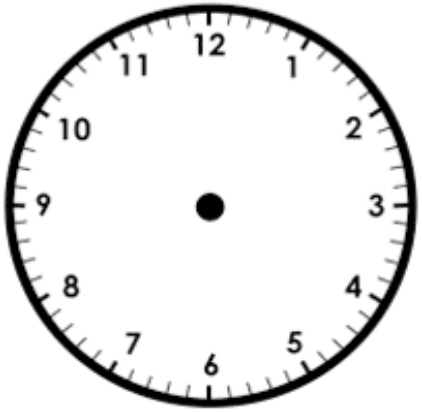

9:12

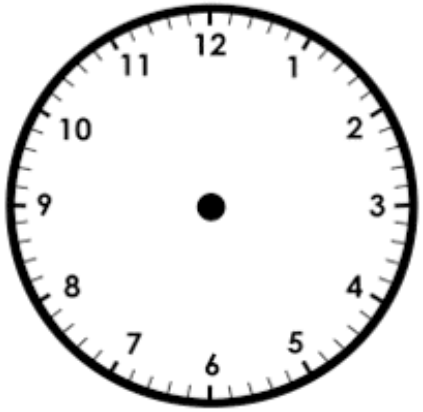

7:22

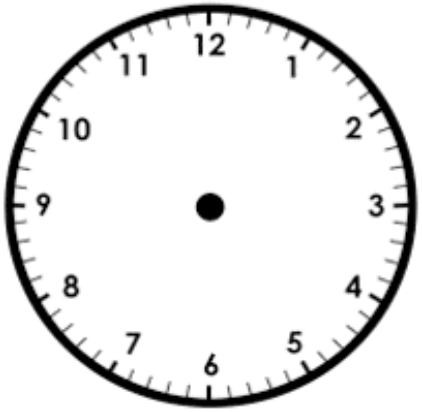

10:18

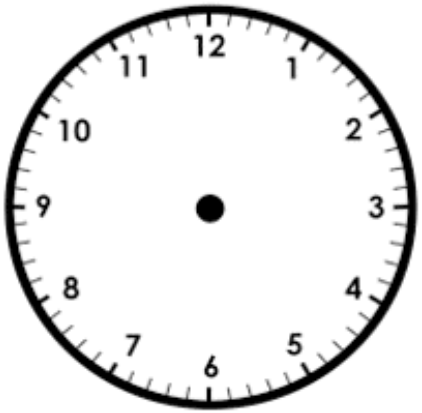

9:28

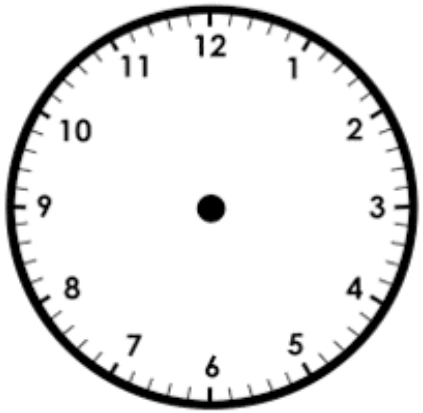

7:16

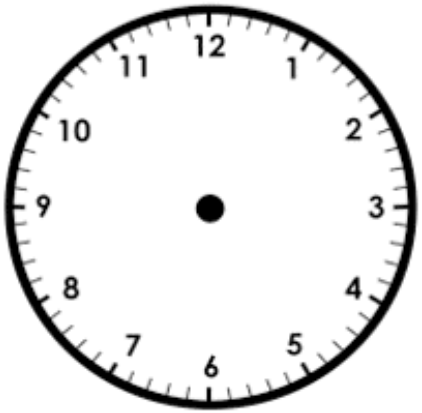

10:30

© Freeology.com